N5 SPTA
N5 Homework
Angle Properties (A)

Show all working – Calculator allowed.

Marks

1. Find the missing angles in each of these diagrams.

a)

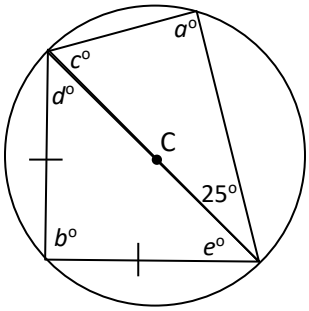

(b)

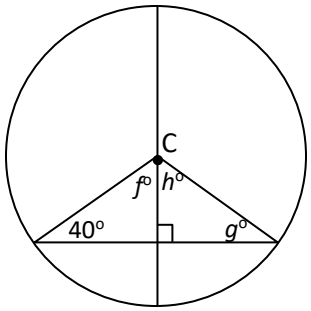

(c)

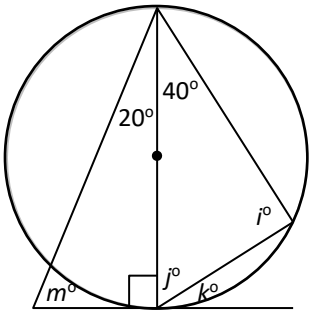

(12)

2

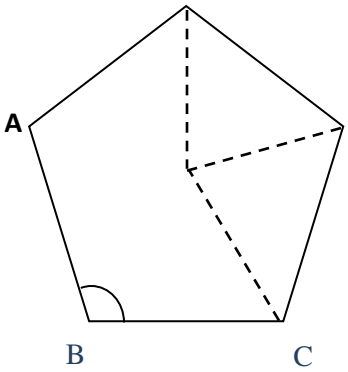

. Calculate the size of angle *ABC*

(3)

3.

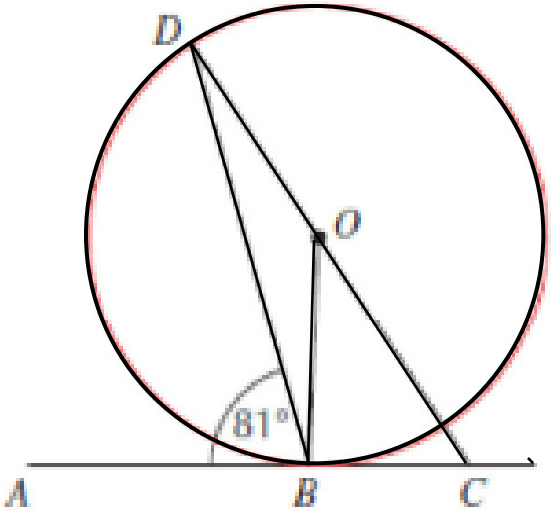

O is the centre of the circle and AC is a tangent at point B.

Calculate the size of angle OCB.

(3)

Total Marks: 18