Higher

Mathematics

Differentiation

Contents

Differentiation 1

1	Introduction to Differentiation	RC	1
2	Finding the Derivative	RC	2
3	Differentiating with Respect to Other Variables	RC	6
4	Rates of Change	RC	7
5	Equations of Tangents	RC	8
6	Increasing and Decreasing Curves	RC	12
7	Stationary Points	RC	13
8	Determining the Nature of Stationary Points	RC	14
9	Curve Sketching	RC	17
13	Closed Intervals	RC	23
14	Graphs of Derivatives	EF	25
15	Optimisation	A	26

CfE Edition

This document was produced specially for the HSN.uk.net website, and we require that any copies or derivative works attribute the work to Higher Still Notes.

For more details about the copyright on these notes, please see http://creativecommons.org/licenses/by-nc-sa/2.5/scotland/

Differentiation

1 Introduction to Differentiation RC

From our work on Straight Lines, we saw that the gradient (or "steepness") of a line is constant. However, the "steepness" of other curves may not be the same at all points.

In order to measure the "steepness" of other curves, we can use lines which give an increasingly good approximation to the curve at a particular point.

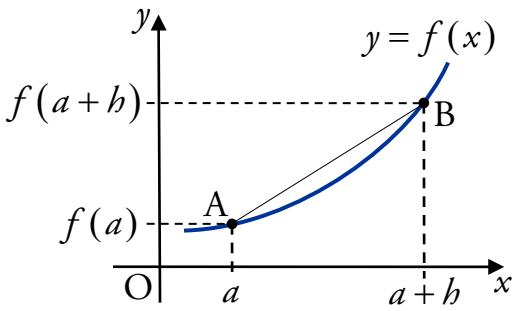

On the curve with equation $y = f(x)$, suppose point A has coordinates $(a, f(a))$.

At the point B where $x = a + h$, we have $y = f(a+h)$.

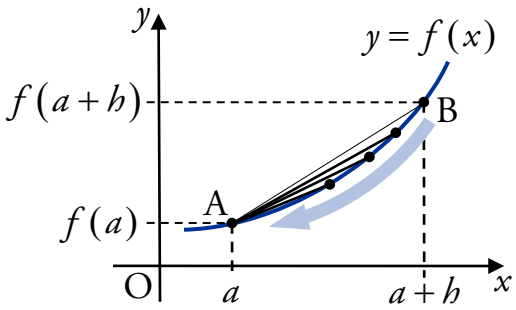

Thus the chord AB has gradient

$$m_{AB} = \frac{f(a+h) - f(a)}{a+h-a} = \frac{f(a+h) - f(a)}{h}.$$

If we let h get smaller and smaller, i.e. $h \to 0$, then B moves closer to A. This means that m_{AB} gives a better estimate of the "steepness" of the curve at the point A.

We use the notation $f'(a)$ for the "steepness" of the curve when $x = a$. So

$$f'(a) = \lim_{h \to 0} \frac{f(a+h) - f(a)}{h}.$$

Given a curve with equation $y = f(x)$, an expression for $f'(x)$ is called the **derivative** and the process of finding this is called **differentiation**.

It is possible to use this definition directly to find derivates, but you will not be expected to do this. Instead, we will learn rules which allow us to quickly find derivatives for certain curves.

2 Finding the Derivative RC

The basic rule for differentiating $f(x)=x^n$, $n\in\mathbb{R}$, with respect to x is:

If $f(x)=x^n$ then $f'(x)=nx^{n-1}$.

Stated simply: the power (n) multiplies to the front of the x term, and the power lowers by one (giving $n-1$).

EXAMPLES

1. Given $f(x)=x^4$, find $f'(x)$.

$$f'(x)=4x^3.$$

2. Differentiate $f(x)=x^{-3}$, $x\neq 0$, with respect to x.

$$f'(x)=-3x^{-4}.$$

For an expression of the form $y=\ldots$, we denote the derivative with respect to x by $\frac{dy}{dx}$.

EXAMPLE

3. Differentiate $y=x^{-\frac{1}{3}}$, $x\neq 0$, with respect to x.

$$\frac{dy}{dx}=-\tfrac{1}{3}x^{-\frac{4}{3}}.$$

When finding the derivative of an expression with respect to x, we use the notation $\frac{d}{dx}$.

EXAMPLE

4. Find the derivative of $x^{\frac{3}{2}}$, $x\geq 0$, with respect to x.

$$\frac{d}{dx}\left(x^{\frac{3}{2}}\right)=\tfrac{3}{2}x^{\frac{1}{2}}.$$

Preparing to differentiate

It is important that before you differentiate, all brackets are multiplied out and there are no fractions with an x term in the denominator (bottom line).

For example:

$$\frac{1}{x^3}=x^{-3} \qquad \frac{3}{x^2}=3x^{-2} \qquad \frac{1}{\sqrt{x}}=x^{-\frac{1}{2}} \qquad \frac{1}{4x^5}=\tfrac{1}{4}x^{-5} \qquad \frac{5}{4\sqrt[3]{x}^2}=\tfrac{5}{4}x^{-\frac{2}{3}}.$$

EXAMPLES

1. Differentiate $\sqrt{x}$ with respect to x, where $x > 0$.

$$\sqrt{x} = x^{\frac{1}{2}}$$
$$\frac{d}{dx}\left(x^{\frac{1}{2}}\right) = \frac{1}{2}x^{-\frac{1}{2}}$$
$$= \frac{1}{2\sqrt{x}}.$$

Note
It is good practice to tidy up your answer.

2. Given $y = \frac{1}{x^2}$, where $x \neq 0$, find $\frac{dy}{dx}$.

$$y = x^{-2}$$
$$\frac{dy}{dx} = -2x^{-3}$$
$$= -\frac{2}{x^3}.$$

Terms with a coefficient

For any constant a,

$$\text{if } f(x) = a \times g(x) \text{ then } f'(x) = a \times g'(x).$$

Stated simply: constant coefficients are carried through when differentiating.

So if $f(x) = ax^n$ then $f'(x) = anx^{n-1}$.

EXAMPLES

1. A function f is defined by $f(x) = 2x^3$. Find $f'(x)$.

$$f'(x) = 6x^2.$$

2. Differentiate $y = 4x^{-2}$ with respect to x, where $x \neq 0$.

$$\frac{dy}{dx} = -8x^{-3}$$
$$= -\frac{8}{x^3}.$$

3. Differentiate $\frac{2}{x^3}$, $x \neq 0$, with respect to x.

$$\frac{d}{dx}\left(2x^{-3}\right) = -6x^{-4}$$
$$= -\frac{6}{x^4}.$$

4. Given $y = \dfrac{3}{2\sqrt{x}}$, $x > 0$, find $\dfrac{dy}{dx}$.

$$y = \tfrac{3}{2}x^{-\frac{1}{2}}$$
$$\frac{dy}{dx} = -\tfrac{3}{4}x^{-\frac{3}{2}}$$
$$= -\frac{3}{4\sqrt{x}^3}.$$

Differentiating more than one term

The following rule allows us to differentiate expressions with several terms.

If $f(x) = g(x) + h(x)$ then $f'(x) = g'(x) + h'(x)$.

Stated simply: differentiate each term separately.

EXAMPLES

1. A function f is defined for $x \in \mathbb{R}$ by $f(x) = 3x^3 - 2x^2 + 5x$.
   Find $f'(x)$.

$$f'(x) = 9x^2 - 4x + 5.$$

2. Differentiate $y = 2x^4 - 4x^3 + 3x^2 + 6x + 2$ with respect to x.

$$\frac{dy}{dx} = 8x^3 - 12x^2 + 6x + 6.$$

Note

The derivative of an x term (e.g. $3x$, $\frac{1}{2}x$, $-\frac{3}{10}x$) is always a constant.
For example:

$$\tfrac{d}{dx}(6x) = 6, \qquad \tfrac{d}{dx}\left(-\tfrac{1}{2}x\right) = -\tfrac{1}{2}.$$

The derivative of a constant (e.g. 3, 20, π) is always zero.
For example:

$$\tfrac{d}{dx}(3) = 0, \qquad \tfrac{d}{dx}\left(-\tfrac{1}{3}\right) = 0.$$

Differentiating more complex expressions

We will now consider more complex examples where we will have to use several of the rules we have met.

EXAMPLES

1. Differentiate $y = \dfrac{1}{3x\sqrt{x}}$, $x > 0$, with respect to x.

$$y = \frac{1}{3x^{\frac{3}{2}}} = \tfrac{1}{3}x^{-\frac{3}{2}}$$

$$\frac{dy}{dx} = \tfrac{1}{3} \times -\tfrac{3}{2}x^{-\frac{5}{2}}$$

$$= -\tfrac{1}{2}x^{-\frac{5}{2}}$$

$$= -\frac{1}{2\sqrt{x}^5}.$$

Note
You need to be confident working with indices and fractions.

2. Find $\dfrac{dy}{dx}$ when $y = (x-3)(x+2)$.

$$y = (x-3)(x+2)$$

$$= x^2 + 2x - 3x - 6$$

$$= x^2 - x - 6$$

$$\frac{dy}{dx} = 2x - 1.$$

Remember
Before differentiating, the brackets must be multiplied out.

3. A function f is defined for $x \neq 0$ by $f(x) = \dfrac{x}{5} + \dfrac{1}{x^2}$. Find $f'(x)$.

$$f(x) = \tfrac{1}{5}x + x^{-2}$$

$$f'(x) = \tfrac{1}{5} - 2x^{-3}$$

$$= \tfrac{1}{5} - \frac{2}{x^3}.$$

4. Differentiate $\dfrac{x^4 - 3x^2}{5x}$ with respect to x, where $x \neq 0$.

$$\frac{x^4 - 3x^2}{5x} = \frac{x^4}{5x} - \frac{3x^2}{5x}$$

$$= \tfrac{1}{5}x^3 - \tfrac{3}{5}x$$

$$\frac{d}{dx}\left(\tfrac{1}{5}x^3 - \tfrac{3}{5}x\right) = \tfrac{3}{5}x^2 - \tfrac{3}{5}.$$

5. Differentiate $\dfrac{x^3+3x^2-6x}{\sqrt{x}}$, $x>0$, with respect to x.

$$\begin{aligned}\frac{x^3+3x^2-6x}{\sqrt{x}} &= \frac{x^3}{x^{\frac{1}{2}}}+\frac{3x^2}{x^{\frac{1}{2}}}-\frac{6x}{x^{\frac{1}{2}}}\\ &= x^{3-\frac{1}{2}}+3x^{2-\frac{1}{2}}-6x^{1-\frac{1}{2}}\\ &= x^{\frac{5}{2}}+3x^{\frac{3}{2}}-6x^{\frac{1}{2}}\end{aligned}$$

$$\begin{aligned}\frac{d}{dx}\left(x^{\frac{5}{2}}+3x^{\frac{3}{2}}-6x^{\frac{1}{2}}\right) &= \tfrac{5}{2}x^{\frac{3}{2}}-\tfrac{9}{2}x^{\frac{1}{2}}-3x^{-\frac{1}{2}}\\ &= \tfrac{5}{2}\sqrt{x}^3-\tfrac{9}{2}\sqrt{x}-\frac{3}{\sqrt{x}}.\end{aligned}$$

Remember
$\dfrac{x^a}{x^b}=x^{a-b}$.

6. Find the derivative of $y=\sqrt{x}\left(x^2+\sqrt[3]{x}\right)$, $x>0$, with respect to x.

$$y=x^{\frac{1}{2}}\left(x^2+x^{\frac{1}{3}}\right)=x^{\frac{5}{2}}+x^{\frac{5}{6}}$$

$$\begin{aligned}\frac{dy}{dx} &= \tfrac{5}{2}x^{\frac{3}{2}}+\tfrac{5}{6}x^{-\frac{1}{6}}\\ &= \tfrac{5}{2}\sqrt{x}^3+\frac{5}{6\sqrt[6]{x}}.\end{aligned}$$

Remember
$x^a x^b = x^{a+b}$.

3 Differentiating with Respect to Other Variables RC

So far we have differentiated functions and expressions with respect to x. However, the rules we have been using still apply if we differentiate with respect to any other variable. When modelling real-life problems we often use appropriate variable names, such as t for time and V for volume.

EXAMPLES

1. Differentiate $3t^2-2t$ with respect to t.

$$\frac{d}{dt}\left(3t^2-2t\right)=6t-2.$$

2. Given $A(r)=\pi r^2$, find $A'(r)$.

$$A(r)=\pi r^2$$
$$A'(r)=2\pi r.$$

Remember
π is just a constant.

When differentiating with respect to a certain variable, all other variables are treated as constants.

EXAMPLE

3. Differentiate px^2 with respect to p.

$$\frac{d}{dp}\left(px^2\right)=x^2.$$

Note
Since we are differentiating with respect to p, we treat x^2 as a constant.

4 Rates of Change RC

The derivative of a function describes its "rate of change". This can be evaluated for specific values by substituting them into the derivative.

EXAMPLES

1. Given $f(x)=2x^5$, find the rate of change of f when $x=3$.

$$f'(x)=10x^4$$
$$f'(3)=10(3)^4=10\times 81=810.$$

2. Given $y=\dfrac{1}{x^{\frac{2}{3}}}$ for $x\neq 0$, calculate the rate of change of y when $x=8$.

$$y=x^{-\frac{2}{3}}$$
$$\frac{dy}{dx}=-\tfrac{2}{3}x^{-\frac{5}{3}}$$
$$=-\frac{2}{3x^{\frac{5}{3}}}$$
$$=-\frac{2}{3\sqrt[3]{x}^5}.$$

At $x=8$, $\dfrac{dy}{dx}=-\dfrac{2}{3\sqrt[3]{8}^5}$
$$=-\frac{2}{3\times 2^5}$$
$$=-\tfrac{2}{96}$$
$$=-\tfrac{1}{48}.$$

Displacement, velocity and acceleration

The velocity v of an object is defined as the rate of change of displacement s with respect to time t. That is:

$$v=\frac{ds}{dt}.$$

Also, acceleration a is defined as the rate of change of velocity with respect to time:

$$a=\frac{dv}{dt}.$$

EXAMPLE

3. A ball is thrown so that its displacement s after t seconds is given by $s(t)=12t-5t^2$.
Find its velocity after 2 seconds.

$v(t)=s'(t)$

$=12-10t$ by differentiating $s(t)=12t-5t^2$ with respect to t.

Substitute $t=2$ into $v(t)$:

$v(2)=23-10(2)=3.$

After 2 seconds, the ball has velocity 3 metres per second.

5 Equations of Tangents RC

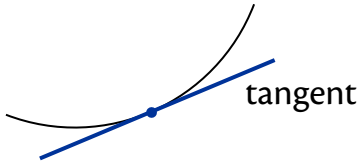

As we already know, the gradient of a straight line is constant. We can determine the gradient of a curve, at a particular point, by considering a straight line which touches the curve at the point. This line is called a **tangent**.

The gradient of the tangent to a curve $y = f(x)$ at $x = a$ is given by $f'(a)$.

This is the same as finding the rate of change of f at a.

To work out the equation of a tangent we use $y - b = m(x - a)$. Therefore we need to know two things about the tangent:

- a point, of which at least one coordinate will be given;
- the gradient, which is calculated by differentiating and substituting in the value of x at the required point.

EXAMPLES

1. Find the equation of the tangent to the curve with equation $y = x^2 - 3$ at the point $(2, 1)$.

We know the tangent passes through $(2, 1)$.

To find its equation, we need the gradient at the point where $x = 2$:

$$y = x^2 - 3$$

$$\frac{dy}{dx} = 2x$$

At $x = 2$, $m = 2 \times 2 = 4$.

Now we have the point $(2, 1)$ and the gradient $m = 4$, so we can find the equation of the tangent:

$$y - b = m(x - a)$$

$$y - 1 = 4(x - 2)$$

$$y - 1 = 4x - 8$$

$$4x - y - 7 = 0.$$

2. Find the equation of the tangent to the curve with equation $y = x^3 - 2x$ at the point where $x = -1$.

We need a point on the tangent. Using the given x-coordinate, we can find the y-coordinate of the point on the curve:

$$\begin{aligned} y &= x^3 - 2x \\ &= (-1)^3 - 2(-1) \\ &= -1 + 2 \\ &= 1 \qquad \text{So the point is } (-1, -1). \end{aligned}$$

We also need the gradient at the point where $x = -1$:

$$y = x^3 - 2x$$

$$\frac{dy}{dx} = 3x^2 - 2$$

At $x = -1$, $m = 3(-1)^2 - 2 = 1$.

Now we have the point $(-1, 1)$ and the gradient $m = 1$, so the equation of the tangent is:

$$\begin{aligned} y - b &= m(x - a) \\ y - 1 &= 1(x + 1) \\ x - y + 2 &= 0. \end{aligned}$$

3.

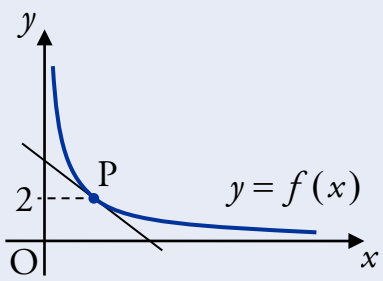

A function f is defined for $x > 0$ by $f(x) = \frac{1}{x}$.

Find the equation of the tangent to the curve $y = f(x)$ at P.

We need a point on the tangent. Using the given y-coordinate, we can find the x-coordinate of the point P:

$$\begin{aligned} f(x) &= 2 \\ \frac{1}{x} &= 2 \\ x &= \tfrac{1}{2} \qquad \text{So the point is } \left(\tfrac{1}{2}, 2\right). \end{aligned}$$

We also need the gradient at the point where $x = \frac{1}{2}$:

$$f(x) = x^{-1}$$
$$f'(x) = -x^{-2}$$
$$= -\frac{1}{x^2}.$$

At $x = \frac{1}{2}$, $m = -\frac{1}{\frac{1}{4}} = -4.$

Now we have the point $\left(\frac{1}{2}, 2\right)$ and the gradient $m = -4$, so the equation of the tangent is:

$$y - b = m(x - a)$$
$$y - 2 = -4\left(x - \tfrac{1}{2}\right)$$
$$y - 2 = -4x + 2$$
$$4x + y - 4 = 0.$$

4. Find the equation of the tangent to the curve $y = \sqrt[3]{x}^2$ at the point where $x = -8$.

We need a point on the tangent. Using the given x-coordinate, we can work out the y-coordinate:

$$y = \sqrt[3]{-8}^2$$
$$= (-2)^2$$
$$= 4 \qquad \text{So the point is } (-8, 4).$$

We also need the gradient at the point where $x = -8$:

$$y = \sqrt[3]{x}^2 = x^{\frac{2}{3}}$$
$$\frac{dy}{dx} = \tfrac{2}{3}x^{-\frac{1}{3}}$$
$$= \frac{2}{3\sqrt[3]{x}}$$

At $x = -8$, $m = \dfrac{2}{3\sqrt[3]{8}}$

$$= \frac{2}{3 \times 2}$$
$$= \tfrac{1}{3}.$$

Now we have the point $(-8, 4)$ and the gradient $m = \frac{1}{3}$, so the equation of the tangent is:

$$y - b = m(x - a)$$
$$y - 4 = \tfrac{1}{3}(x + 8)$$
$$3y - 12 = x + 8$$
$$x - 3y + 20 = 0.$$

5. A curve has equation $y = \frac{1}{3}x^3 - \frac{1}{2}x^2 + 2x + 5$.
Find the coordinates of the points on the curve where the tangent has gradient 4.

The derivative gives the gradient of the tangent:

$$\frac{dy}{dx} = x^2 - x + 2.$$

We want to find where this is equal to 4:

$$\begin{aligned} x^2 - x + 2 &= 4 \\ x^2 - x - 2 &= 0 \\ (x+1)(x-2) &= 0 \\ x = -1 \text{ or } x &= 2. \end{aligned}$$

Remember
Before solving a quadratic equation you need to rearrange to get "quadratic = 0".

Now we can find the y-coordinates by using the equation of the curve:

$$\begin{aligned} y &= \tfrac{1}{3}(-1)^3 - \tfrac{1}{2}(-1)^2 + 2(-1) + 5 \\ &= -\tfrac{1}{3} - \tfrac{1}{2} - 2 + 5 \\ &= 3 - \tfrac{5}{6} \\ &= \tfrac{13}{6} \end{aligned}$$

$$\begin{aligned} y &= \tfrac{1}{3}(2)^3 - \tfrac{1}{2}(2)^2 + 2(2) + 5 \\ &= \tfrac{8}{3} - \tfrac{4}{2} + 4 + 5 \\ &= 7 + \tfrac{8}{3} \\ &= \tfrac{29}{3}. \end{aligned}$$

So the points are $\left(-1, \frac{13}{6}\right)$ and $\left(2, \frac{29}{3}\right)$.

6 Increasing and Decreasing Curves RC

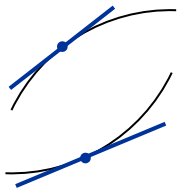

A curve is said to be **strictly increasing** when $\frac{dy}{dx} > 0$.

This is because when $\frac{dy}{dx} > 0$, tangents will slope upwards from left to right since their gradients are positive. This means the curve is also "moving upwards", i.e. strictly increasing.

Similarly:

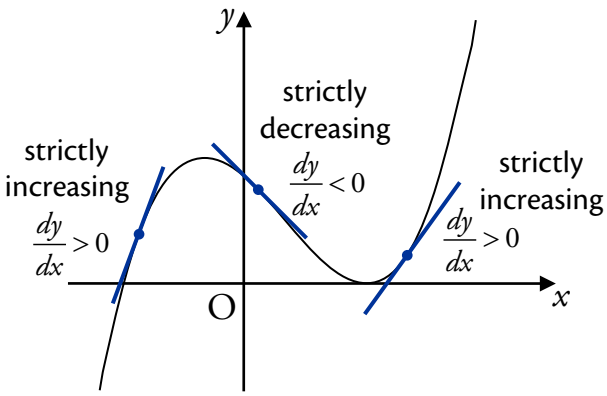

A curve is said to be **strictly decreasing** when $\frac{dy}{dx} < 0$.

EXAMPLES

1. A curve has equation $y = 4x^2 + \frac{2}{\sqrt{x}}$.

   Determine whether the curve is increasing or decreasing at $x = 10$.

$$y = 4x^2 + 2x^{-\frac{1}{2}}$$

$$\frac{dy}{dx} = 8x - x^{-\frac{3}{2}}$$

$$= 8x - \frac{1}{\sqrt{x}^3}.$$

When $x = 10$, $\frac{dy}{dx} = 8 \times 10 - \frac{1}{\sqrt{10}^3}$

$$= 80 - \frac{1}{10\sqrt{10}}$$

$$> 0.$$

Note

$\frac{1}{10\sqrt{10}} < 1.$

Since $\frac{dy}{dx} > 0$, the curve is increasing when $x = 10$.

2. Show that the curve $y = \frac{1}{3}x^3 + x^2 + x - 4$ is never decreasing.

$$\frac{dy}{dx} = x^2 + 2x + 1$$
$$= (x+1)^2$$
$$\geq 0.$$

Remember
The result of squaring any number is always greater than, or equal to, zero.

Since $\frac{dy}{dx}$ is never less than zero, the curve is never decreasing.

7 Stationary Points RC

At some points, a curve may be neither increasing nor decreasing – we say that the curve is **stationary** at these points.

This means that the gradient of the tangent to the curve is zero at stationary points, so we can find them by solving $f'(x) = 0$ or $\frac{dy}{dx} = 0$.

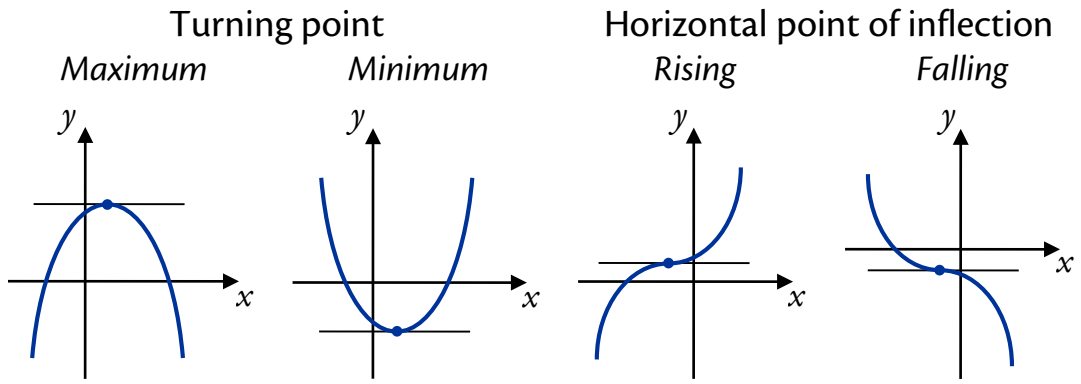

The four possible stationary points are:

A stationary point's nature (type) is determined by the behaviour of the graph to its left and right. This is often done using a "nature table".

8 Determining the Nature of Stationary Points RC

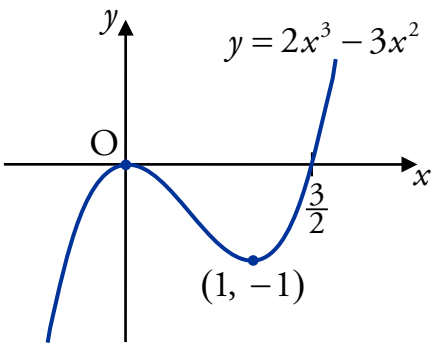

To illustrate the method used to find stationary points and determine their nature, we will do this for the graph of $f(x)=2x^3-9x^2+12x+4$.

Step 1

Differentiate the function.

$$f'(x)=6x^2-18x+12$$

Step 2

Find the stationary values by solving $f'(x)=0$.

$$\begin{aligned} f'(x)&=0\\ 6x^2-18x+12&=0\\ 6\left(x^2-3x+2\right)&=0 \quad (\div 6)\\ (x-1)(x-2)&=0\\ x=1 \text{ or } x&=2 \end{aligned}$$

Step 3

Find the y-coordinates of the stationary points.

$f(1)=9$ so $(1,9)$ is a stat. pt.
$f(2)=8$ so $(2,8)$ is a stat. pt.

Step 4

Write the stationary values in the top row of the nature table, with arrows leading in and out of them.

x	$\rightarrow$	1	$\rightarrow$	$\rightarrow$	2	$\rightarrow$
$f'(x)$						
Graph						

Step 5

Calculate $f'(x)$ for the values in the table, and record the results. This gives the gradient at these x values, so zeros confirm that stationary points exist here.

x	$\rightarrow$	1	$\rightarrow$	$\rightarrow$	2	$\rightarrow$
$f'(x)$		0			0	
Graph						

Step 6

Calculate $f'(x)$ for values slightly lower and higher than the stationary values and record the sign in the second row, e.g. $f'(0.8)>0$ so enter $+$ in the first cell.

x	$\rightarrow$	1	$\rightarrow$	$\rightarrow$	2	$\rightarrow$
$f'(x)$	$+$	0	$-$	$-$	0	$+$
Graph						

Step 7

We can now sketch the graph near the stationary points:
$+$ means the graph is increasing and
$-$ means the graph is decreasing.

x	$\rightarrow$	1	$\rightarrow$	$\rightarrow$	2	$\rightarrow$
$f'(x)$	$+$	0	$-$	$-$	0	$+$
Graph	/	—	\	\	_	/

Step 8

The nature of the stationary points can then be concluded from the sketch.

$(1,9)$ is a max. turning point.
$(2,8)$ is a min. turning point.

EXAMPLES

1. A curve has equation $y = x^3 - 6x^2 + 9x - 4$.
   Find the stationary points on the curve and determine their nature.

Given $y = x^3 - 6x^2 + 9x - 4$,

$$\frac{dy}{dx} = 3x^2 - 12x + 9.$$

Stationary points exist where $\frac{dy}{dx} = 0$:

$$3x^2 - 12x + 9 = 0$$

$$3\left(x^2 - 4x + 3\right) = 0 \quad (\div 3)$$

$$x^2 - 4x + 3 = 0$$

$$(x-1)(x-3) = 0$$

$x - 1 = 0$ or $x - 3 = 0$

$x = 1$ $\quad$ $x = 3$.

When $x = 1$,

$$y = (1)^3 - 6(1)^2 + 9(1) - 4$$
$$= 1 - 6 + 9 - 4$$
$$= 0.$$

Therefore the point is $(1, 0)$.

When $x = 3$,

$$y = (3)^3 - 6(3)^2 + 9(3) - 4$$
$$= 27 - 54 + 27 - 4$$
$$= -4.$$

Therefore the point is $(3, -4)$.

Nature:

x	$\rightarrow$	1	$\rightarrow$	$\rightarrow$	3	$\rightarrow$
$\frac{dy}{dx}$	+	0	−	−	0	+
Graph	/	—	\	\	—	/

So $(1, 0)$ is a maximum turning point,

$(3, -4)$ is a minimum turning point.

2. Find the stationary points of $y = 4x^3 - 2x^4$ and determine their nature.

Given $y = 4x^3 - 2x^4$,

$$\frac{dy}{dx} = 12x^2 - 8x^3.$$

Stationary points exist where $\frac{dy}{dx} = 0$:

$$12x^2 - 8x^3 = 0$$

$$4x^2(3 - 2x) = 0$$

$4x^2 = 0$ or $3 - 2x = 0$

$x = 0$ $\quad$ $x = \frac{3}{2}$.

When $x = 0$,

$$y = 4(0)^3 - 2(0)^4$$
$$= 0.$$

Therefore the point is $(0, 0)$.

When $x = \frac{3}{2}$,

$$y = 4\left(\frac{3}{2}\right)^3 - 2\left(\frac{3}{2}\right)^4$$
$$= \frac{27}{2} - \frac{81}{8}$$
$$= \frac{27}{8}.$$

Therefore the point is $\left(\frac{3}{2}, \frac{27}{8}\right)$.

Nature:

x	$\rightarrow$	0	$\rightarrow$	$\rightarrow$	$\frac{3}{2}$	$\rightarrow$
$\frac{dy}{dx}$	$+$	0	$+$	$+$	0	$-$
Graph	$/$	$-$	$/$	$/$	$-$	$\backslash$

So $(0, 0)$ is a rising point of inflection,

$\left(\frac{3}{2}, \frac{27}{8}\right)$ is a maximum turning point.

3. A curve has equation $y = 2x + \frac{1}{x}$ for $x \neq 0$. Find the x-coordinates of the stationary points on the curve and determine their nature.

Given $y = 2x + x^{-1}$,

$$\frac{dy}{dx} = 2 - x^{-2}$$
$$= 2 - \frac{1}{x^2}.$$

Stationary points exist where $\frac{dy}{dx} = 0$:

$$2 - \frac{1}{x^2} = 0$$
$$2x^2 = 1$$
$$x^2 = \tfrac{1}{2}$$
$$x = \pm\tfrac{1}{\sqrt{2}}.$$

Nature:

x	$\rightarrow$	$-\frac{1}{\sqrt{2}}$	$\rightarrow$	$\rightarrow$	$\frac{1}{\sqrt{2}}$	$\rightarrow$
$\frac{dy}{dx}$	$+$	0	$-$	$-$	0	$+$
Graph	/	—	\	\	_	/

So the point where $x = -\frac{1}{\sqrt{2}}$ is a maximum turning point and the point where $x = \frac{1}{\sqrt{2}}$ is a minimum turning point.

9 Curve Sketching RC

In order to sketch a curve, we first need to find the following:

- x-axis intercepts (roots) – solve $y = 0$;
- y-axis intercept – find y for $x = 0$;
- stationary points and their nature.

EXAMPLE

Sketch the curve with equation $y = 2x^3 - 3x^2$.

y-axis intercept, i.e. $x = 0$:

$$y = 2(0)^3 - 3(0)^2$$
$$= 0.$$

Therefore the point is $(0, 0)$.

x-axis intercepts i.e. $y = 0$:

$$2x^3 - 3x^2 = 0$$
$$x^2(2x - 3) = 0$$

$x^2 = 0$ or $2x - 3 = 0$

$x = 0$ $\quad$ $x = \frac{3}{2}$

$(0, 0)$ $\quad$ $\left(\frac{3}{2}, 0\right)$.

Given $y = 2x^3 - 3x^2$,

$$\frac{dy}{dx} = 6x^2 - 6x.$$

Stationary points exist where $\frac{dy}{dx} = 0$:

$$6x^2 - 6x = 0$$
$$6x(x - 1) = 0$$

$6x = 0$ or $x - 1 = 0$

$x = 0$ $\quad$ $x = 1$.

When $x = 0$,

$$y = 2(0)^3 - 3(0)^2$$
$$= 0.$$

Therefore the point is $(0, 0)$.

When $x = 1$,

$$y = 2(1)^3 - 3(1)^2$$
$$= 2 - 3$$
$$= -1.$$

Therefore the point is $(1, -1)$.

Nature:

x	$\rightarrow$	0	$\rightarrow$	$\rightarrow$	1	$\rightarrow$
$\frac{dy}{dx}$	+	0	−	−	0	+
Graph	/	—	\	\	—	/

$(0, 0)$ is a maximum turning point.

$(1, -1)$ is a minimum turning point.

13 Closed Intervals RC

Sometimes it is necessary to restrict the part of the graph we are looking at using a **closed interval** (also called a restricted domain).

The maximum and minimum y-values can either be at stationary points or at the end points of the closed interval.

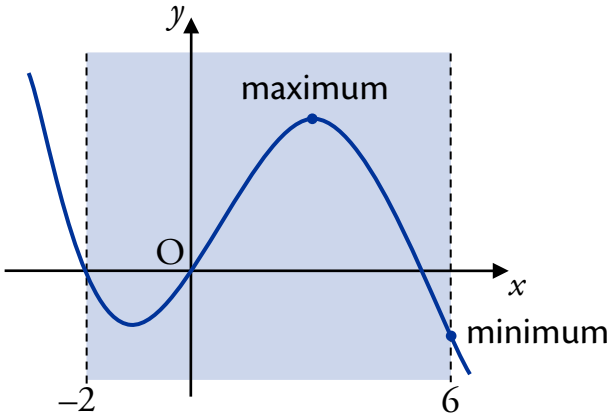

Below is a sketch of a curve with the closed interval $-2 \le x \le 6$ shaded.

Notice that the minimum value occurs at one of the end points in this example. It is important to check for this.

EXAMPLE

A function f is defined for $-1 \le x \le 4$ by $f(x) = 2x^3 - 5x^2 - 4x + 1$.
Find the maximum and minimum value of $f(x)$.

Given $f(x) = 2x^3 - 5x^2 - 4x + 1$,

$$f'(x) = 6x^2 - 10x - 4.$$

Stationary points exist where $f'(x) = 0$:

$$6x^2 - 10x - 4 = 0$$

$$2(3x^2 - 5x - 2) = 0$$

$$(x-2)(3x+1) = 0$$

$$x - 2 = 0 \quad \text{or} \quad 3x + 1 = 0$$

$$x = 2 \qquad\qquad x = -\tfrac{1}{3}.$$

To find coordinates of stationary points:

$$f(2)=2(2)^3-5(2)^2-4(2)+1$$
$$=16-20-8+1$$
$$=-11.$$

Therefore the point is $(2,-11)$.

$$f\left(-\tfrac{1}{3}\right)=2\left(-\tfrac{1}{3}\right)^3-5\left(-\tfrac{1}{3}\right)^2-4\left(-\tfrac{1}{3}\right)+1$$
$$=2\left(-\tfrac{1}{27}\right)-5\left(\tfrac{1}{9}\right)-4\left(\tfrac{1}{3}\right)+1$$
$$=-\tfrac{2}{27}-\tfrac{5}{9}+\tfrac{4}{3}+1$$
$$=\tfrac{46}{27}.$$

Therefore the point is $\left(-\tfrac{1}{3},\tfrac{46}{27}\right)$.

Nature:

x	$\rightarrow$	$-\frac{1}{3}$	$\rightarrow$	$\rightarrow$	2	$\rightarrow$
$f'(x)$	$+$	0	$-$	$-$	0	$+$
Graph	/	—	\	\	_	/

$\left(-\tfrac{1}{3},\tfrac{46}{27}\right)$ is a max. turning point.

$(2,-11)$ is a min. turning point.

Points at extremities of closed interval:

$$f(-1)=2(-1)^3-5(-1)^2-4(-1)+1$$
$$=-2-5+4+1$$
$$=-2.$$

Therefore the point is $(-1,\ -2)$.

$$f(4)=2(4)^3-5(4)^2-4(4)+1$$
$$=128-80-16+1$$
$$=33.$$

Therefore the point is $(4,33)$.

Now we can make a sketch:

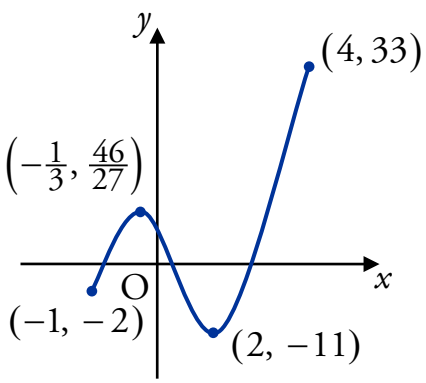

Note
A sketch may help you to decide on the correct answer, but it is not required in the exam.

The maximum value is 33 which occurs when $x=4$.
The minimum value is -11 which occurs when $x=2$.

14 Graphs of Derivatives EF

The derivative of an x^n term is an x^{n-1} term – the power lowers by one. For example, the derivative of a cubic (where x^3 is the highest power of x) is a quadratic (where x^2 is the highest power of x).

When drawing a derived graph:

- All stationary points of the original curve become roots (i.e. lie on the x-axis) on the graph of the derivative.
- Wherever the curve is strictly decreasing, the derivative is negative. So the graph of the derivative will lie below the x-axis – it will take negative values.
- Wherever the curve is strictly increasing, the derivative is positive. So the graph of the derivative will lie above the x-axis – it will take positive values.

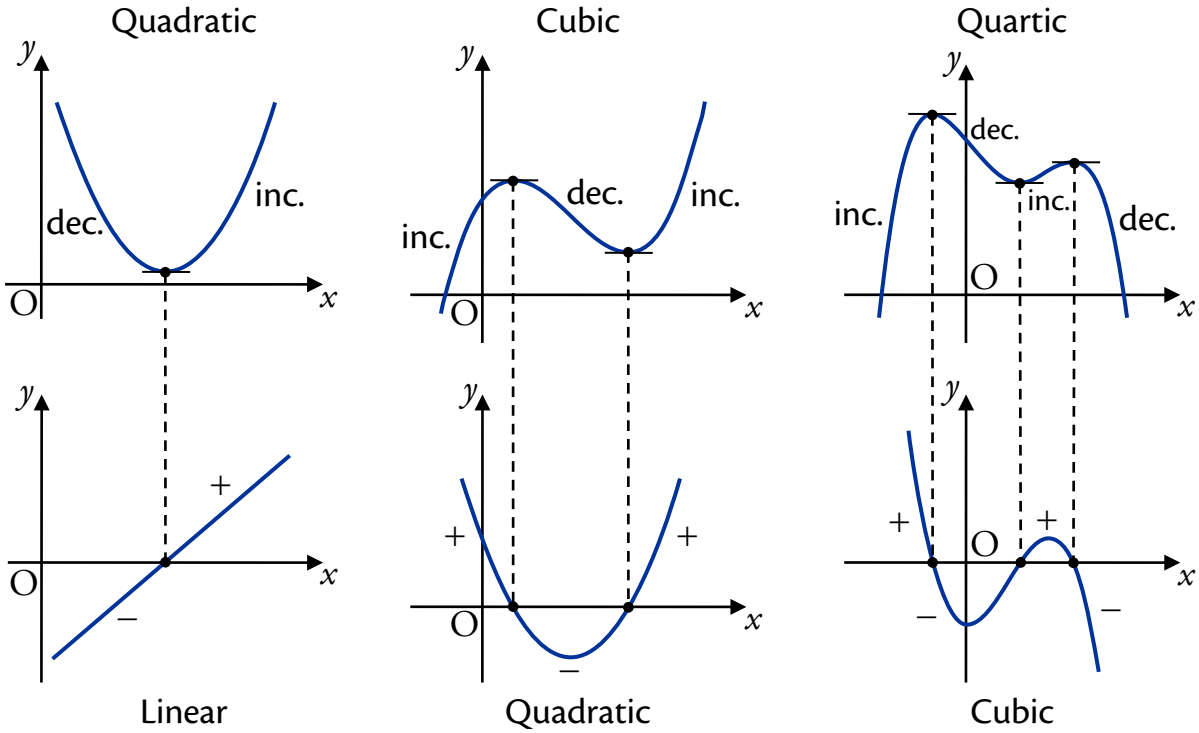

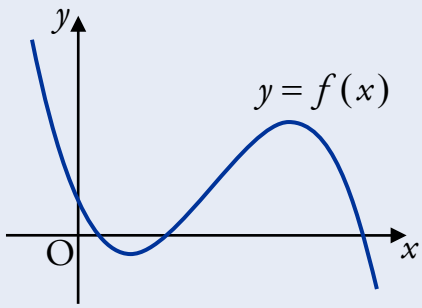

EXAMPLE

The curve $y = f(x)$ shown below is a cubic. It has stationary points where $x = 1$ and $x = 4$.

Sketch the graph of $y = f'(x)$.

Since $y = f(x)$ has stationary points at $x = 1$ and $x = 4$, the graph of $y = f'(x)$ crosses the x-axis at $x = 1$ and $x = 4$.

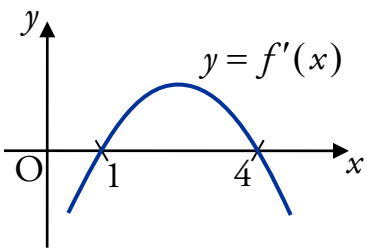

Note
The curve is increasing between the stationary points so the derivative is positive there.

15 Optimisation A

In the section on closed intervals, we saw that it is possible to find maximum and minimum values of a function.

This is often useful in applications; for example a company may have a function $P(x)$ which predicts the profit if £x is spent on raw materials – the management would be very interested in finding the value of x which gave the maximum value of $P(x)$.

The process of finding these optimal values is called **optimisation**.

Sometimes you will have to find the appropriate function before you can start optimisation.

EXAMPLE

1.

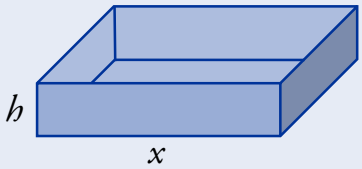

Small wooden trays, with open tops and square bases, are being designed. They must have a volume of 108 cubic centimetres.

The internal length of one side of the base is x centimetres, and the internal height of the tray is h centimetres.

(a) Show that the total internal surface area A of one tray is given by

$$A = x^2 + \frac{432}{x}.$$

(b) Find the dimensions of the tray using the least amount of wood.

(a) Volume = area of base × height

$= x^2 h.$

We are told that the volume is 108 cm^3, so:

$$\text{Volume} = 108$$
$$x^2 h = 108$$
$$h = \frac{108}{x^2}.$$

Let A be the surface area for a particular value of x:

$$A = x^2 + 4xh.$$

We have $h = \dfrac{108}{x^2}$, so:

$$A = x^2 + 4x\left(\frac{108}{x^2}\right)$$
$$= x^2 + \frac{432}{x}.$$

(b) The smallest amount of wood is used when the surface area is minimised.

$$\frac{dA}{dx} = 2x - \frac{432}{x^2}.$$

Stationary points occur when $\dfrac{dA}{dx} = 0$:

$$2x - \frac{432}{x^2} = 0$$
$$x^3 = 216$$
$$x = 6.$$

Nature:

x	$\rightarrow$	6	$\rightarrow$
$\frac{dA}{dx}$	$-$	0	$+$
Graph	\	_	/

So the minimum surface area occurs when $x = 6$. For this value of x:

$$h = \frac{108}{6^2} = 3.$$

So a length and depth of 6 cm and a height of 3 cm uses the least amount of wood.

Optimisation with closed intervals

In practical situations, there may be bounds on the values we can use. For example, the company from before might only have £100 000 available to spend on raw materials. We would need to take this into account when optimising.

Recall from the section on Closed Intervals that the maximum and minimum values of a function can occur at turning points *or* the endpoints of a closed interval.

2.

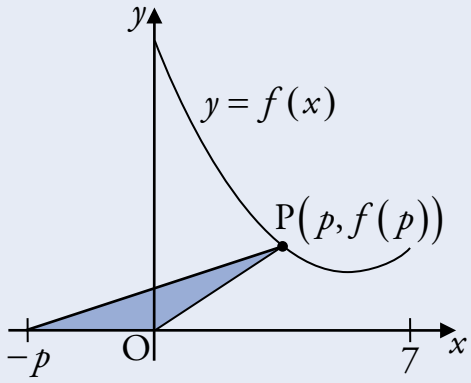

The point P lies on the graph of $f(x) = x^2 - 12x + 45$, between $x = 0$ and $x = 7$.

A triangle is formed with vertices at the origin, P and $(-p, 0)$.

(a) Show that the area, A square units, of this triangle is given by

$$A = \tfrac{1}{2}p^3 - 6p^2 + \tfrac{45}{2}p.$$

(b) Find the greatest possible value of A and the corresponding value of p for which it occurs.

(a) The area of the triangle is

$$\begin{aligned} A &= \tfrac{1}{2} \times \text{base} \times \text{height} \\ &= \tfrac{1}{2} \times p \times f(p) \\ &= \tfrac{1}{2}p\left(p^2 - 12p + 45\right) \\ &= \tfrac{1}{2}p^3 - 6p^2 + \tfrac{45}{2}p. \end{aligned}$$

(b) The greatest value occurs at a stationary point or an endpoint.

At stationary points $\frac{dA}{dp}=0$:

$$\frac{dA}{dp}=\tfrac{3}{2}p^2-12p+\tfrac{45}{2}=0$$
$$3p^2-24p+45=0$$
$$p^2-8p+15=0$$
$$(p-3)(p-5)=0$$
$$p=3 \quad \text{or} \quad p=5.$$

Now evaluate A at the stationary points and endpoints:

- when $p=0$, $A=0$;
- when $p=3$, $A=\frac{1}{2}\times 3^3-6\times 3^2+\frac{45}{2}\times 3=27$;
- when $p=5$, $A=\frac{1}{2}\times 5^3-6\times 5^2+\frac{45}{2}\times 5=25$;
- when $p=7$, $A=\frac{1}{2}\times 7^3-6\times 7^2+\frac{45}{2}\times 7=35$.

So the greatest possible value of A is 35, which occurs when $p=7$.